Find the figure that completes the puzzle.

1.

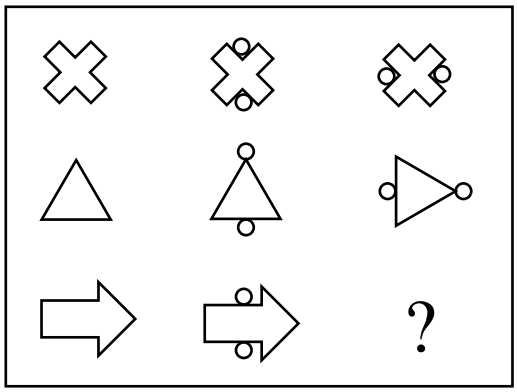

A) 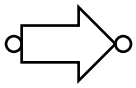

B) 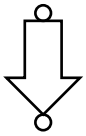

C) 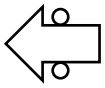

D) 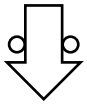

2.

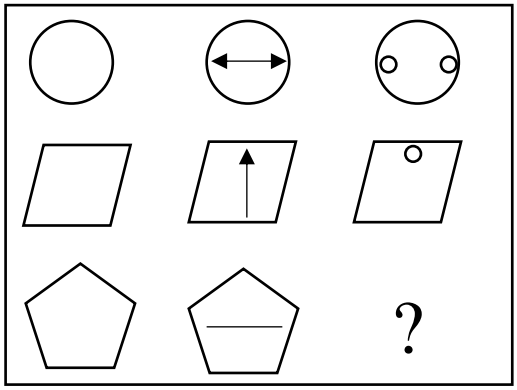

A) 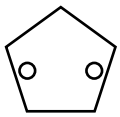

B) 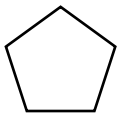

C) 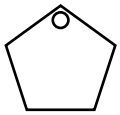

D) 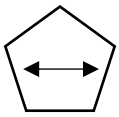

3.

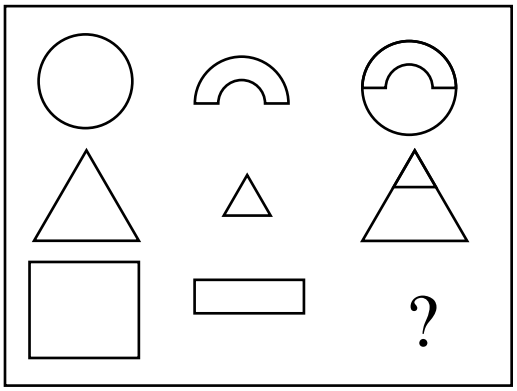

A) 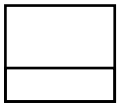

B) 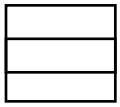

C) 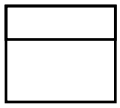

D) 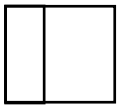

4.

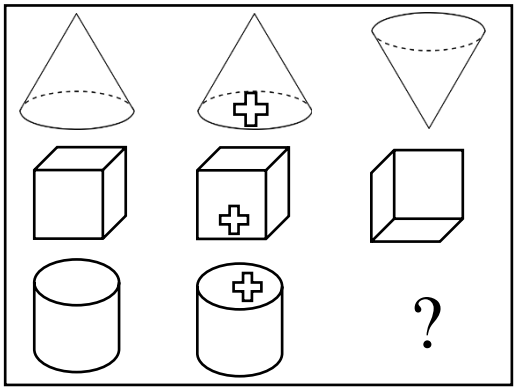

A) 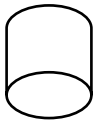

B) 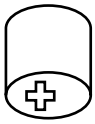

C) 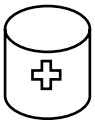

D) 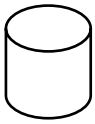

5.

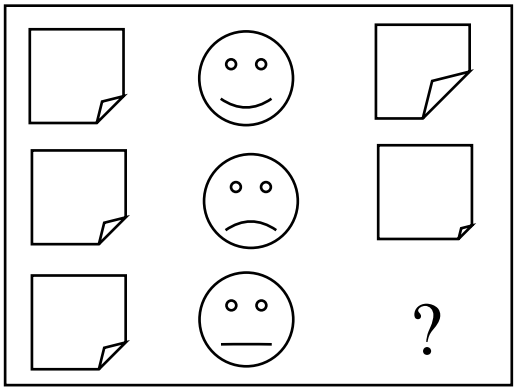

A) 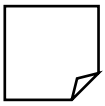

B) 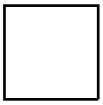

C) 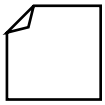

D) 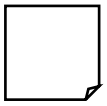

6.

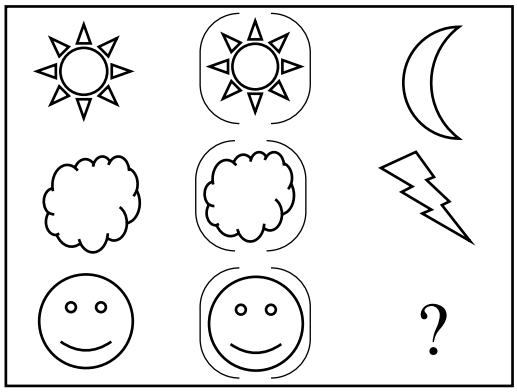

A) 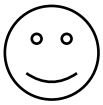

B) 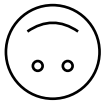

C) 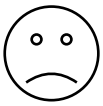

D) 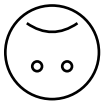

7.

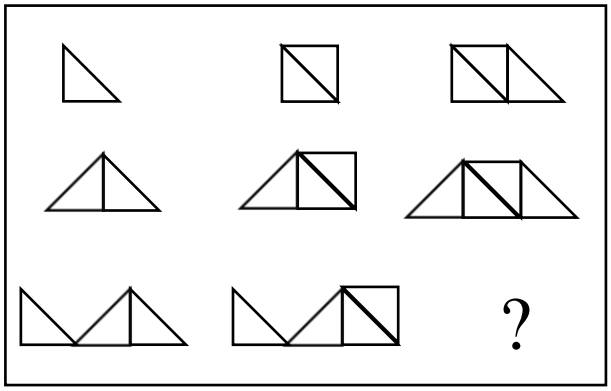

A) 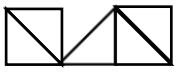

B) 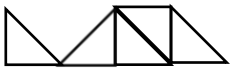

C) 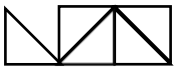

D) 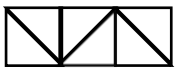

8.

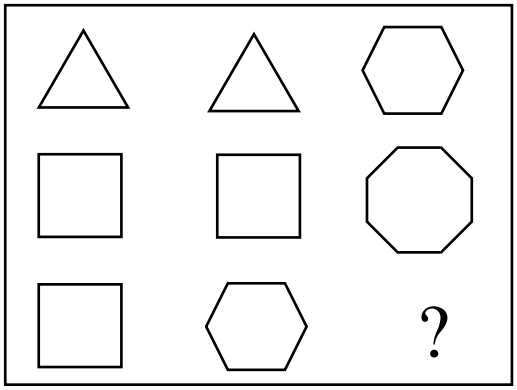

A) 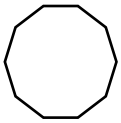

B) 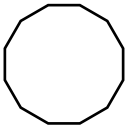

C) 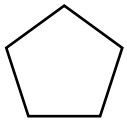

D) 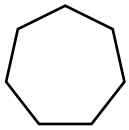

9.

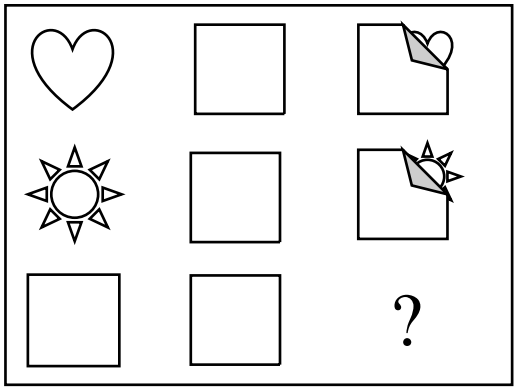

A) 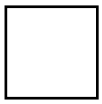

B) 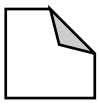

C) 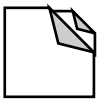

D) 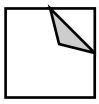

10.

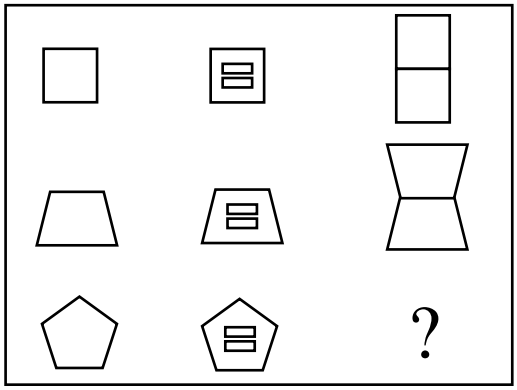

A) 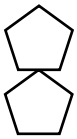

B) 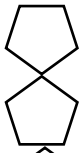

C) 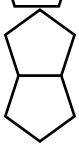

D) 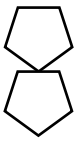

TACHS Ability 1

CADDELL PREP™

11. 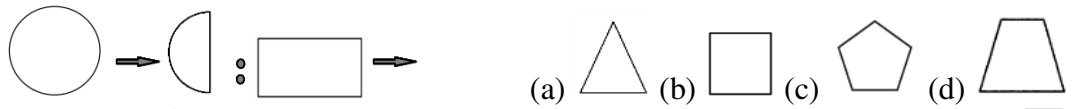

12. 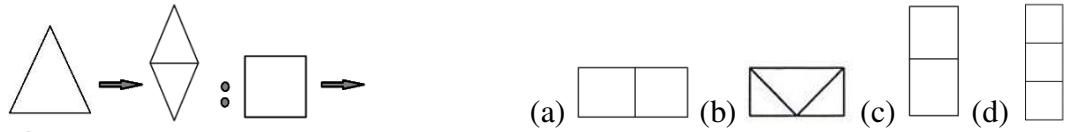

13. 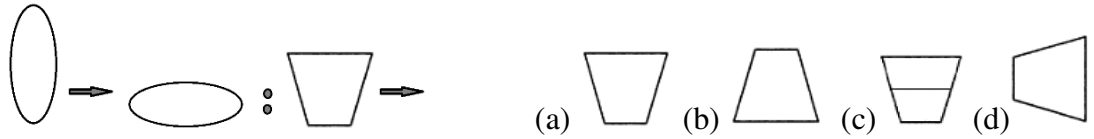

14. 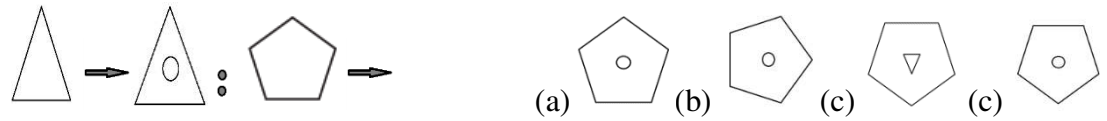

15. 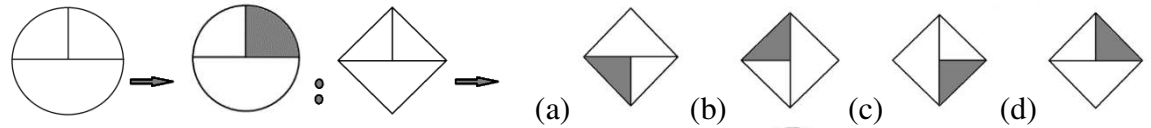

16. 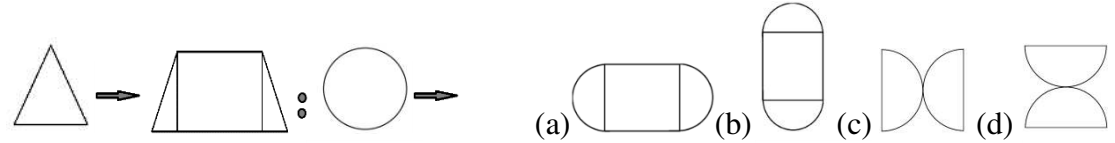

17. 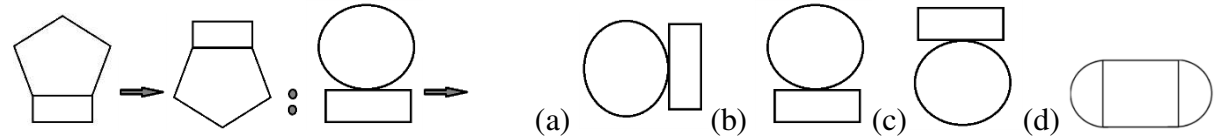

18. 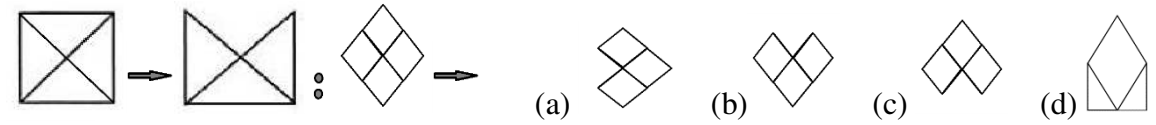

19. 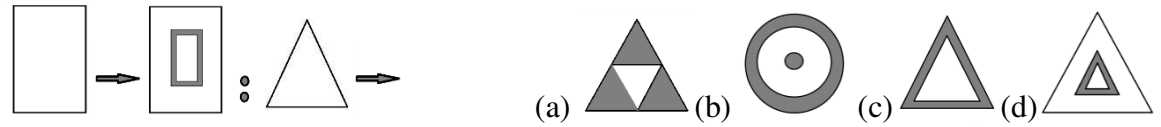

20. 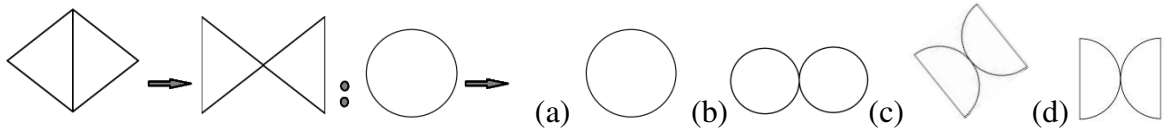

21. 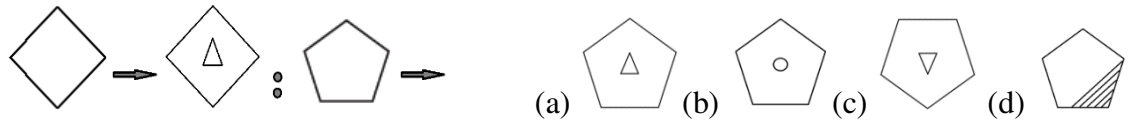

22. 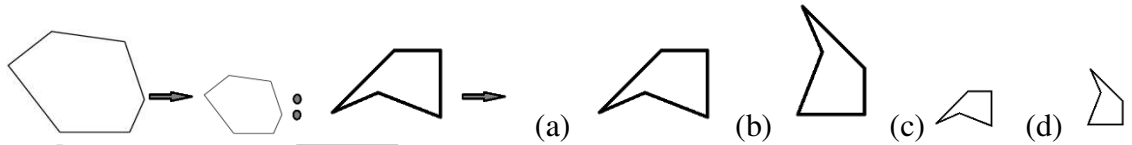

23. 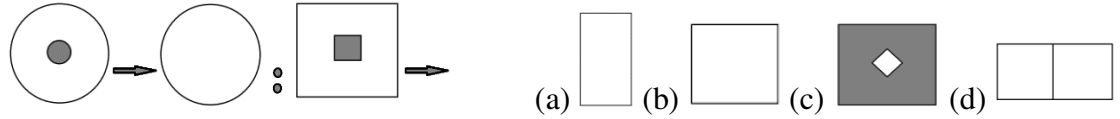

24. 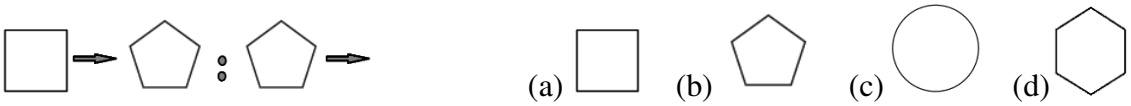

25. 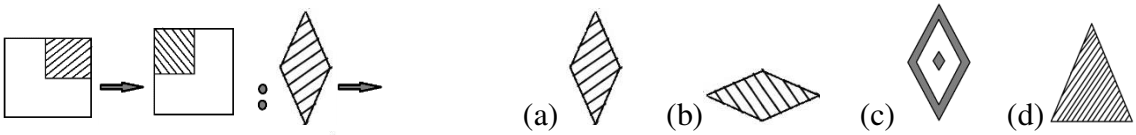

26. 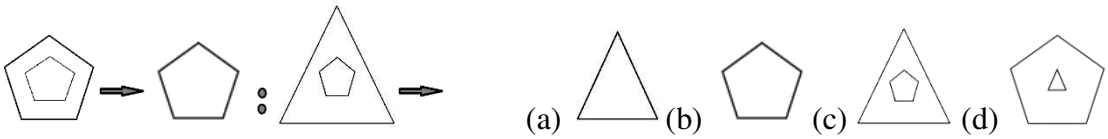

27. 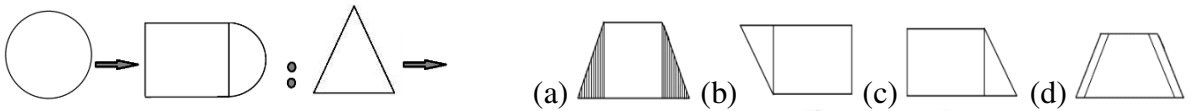

28. 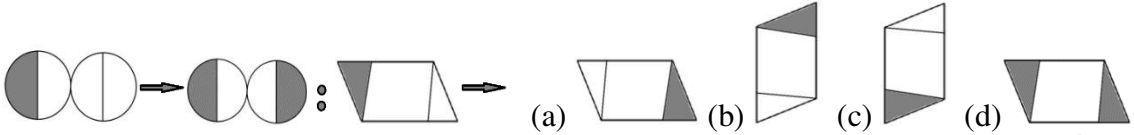

29. 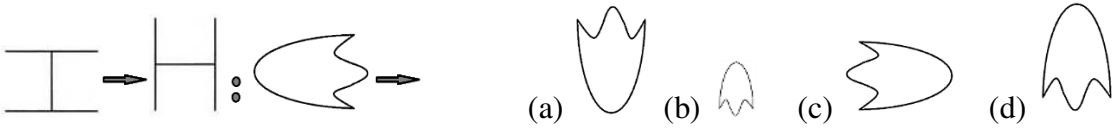

30. 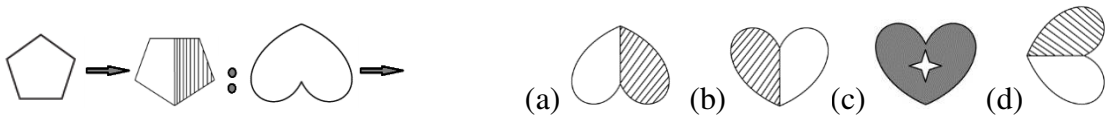